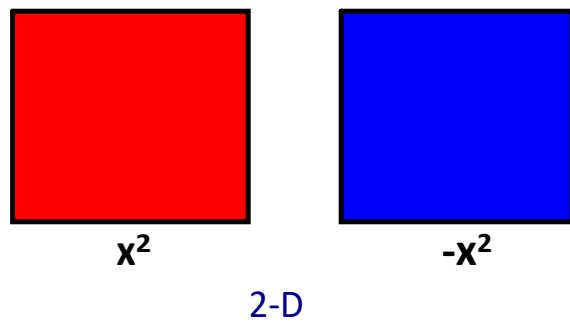
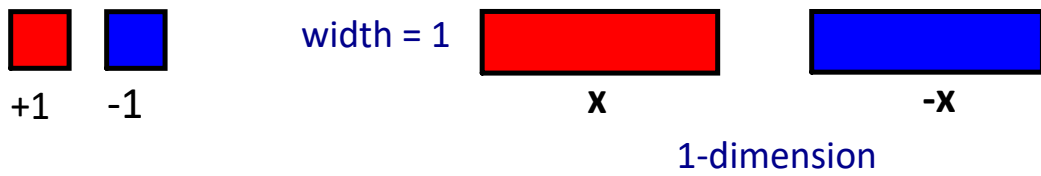
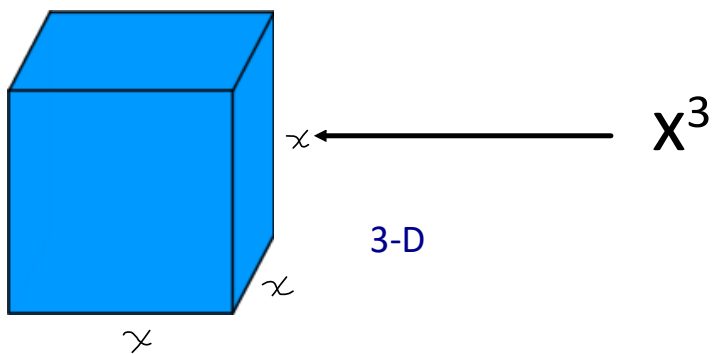


## 1.5 Algebraic Models




What would  $x^3$  look like?



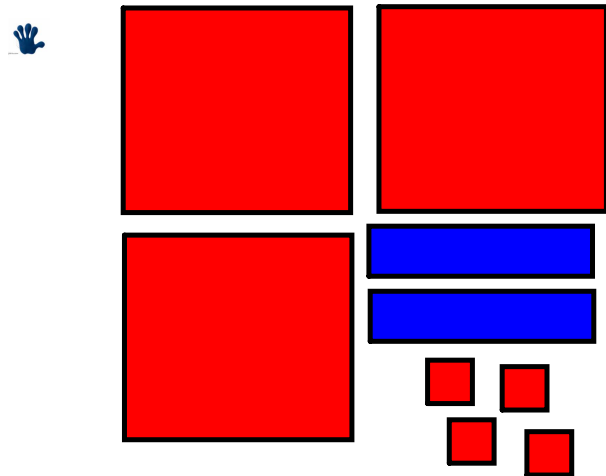
Express the following polynomials with algetiles

Shaded = negative

a)  $-x^2 + 4x - 3$



b)  $3x^2 - 2x + 4$





**When you are done:**  
**Pg. 104-106 Investigate!**  
**Complete # 1-8 in class**

*Homework: Pg. 107 # 1-4, 6-9*